# Network flows - first introduction

*Original application (product of cold war)*

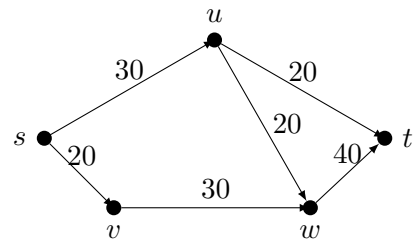

Suppose country $X$ enters into a war. How quickly can $X$ move tank from storage $s$ to the target $t$ (battle ground)? The tanks are moved on a railroad. Every link gives the capacity how many tank a day can be transported.

**1:** How many tanks per day can be delivered to the battleground? Is the solution unique?

**Problem:** (Directed) graph $G$, source $s$, sink $t$, capacities $u : E(G) \to \mathbb{R}_+$.
**Network** is $(G, u, s, t)$.

Input: Network $(G, u, s, t)$
Output: $s$-$t$-flow of maximum value

**$s$-$t$-flow** $f$ is a function $f : E(G) \to \mathbb{R}_+$.
**Value** of $f$ is $\sum_{su \in E} f(su) - \sum_{us \in E} f(us)$ i.e. leaving $-$ entering to $s$.

**2:** How $f$ looks around one vertex of the network? (what must $f$ satisfy?)

**3:**

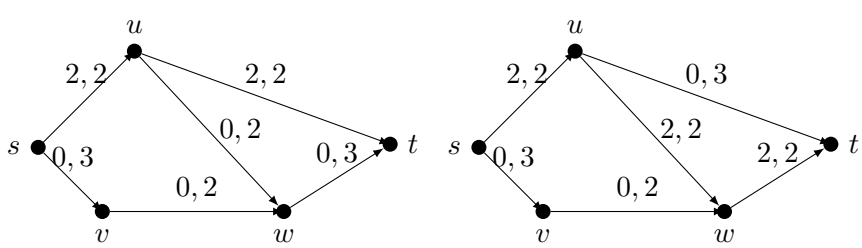

How to improve these flows to be maximum? Description on edges are values of $f, u$.

**4:** After the improvement, how do you argue that nobody can further improve?

Let $A \subset V(G)$ such that $s \in A$ and $t \notin A$. Use $\delta^+(A)$ to denote set of edges $uv$, where $u \in A$ and $v \notin A$ (edges leaving $A$). Use $\delta^-(A)$ to denote set of edges $uv$, where $u \notin A$ and $v \in A$ (edges entering $A$).
**Capacity** of $s$-$t$-cut $A$ is $\sum_{e \in \delta^+(A)} u(e)$.

**5:** Prove that for $A$ and any flow $f$ holds
(a) $\text{value}(f) = \sum_{e \in \delta^+(A)} f(e) - \sum_{e \in \delta^-(A)} f(e)$
(b) $\text{value}(f) \leq \sum_{e \in \delta^+(A)} u(e)$

This proves the *obvious* observation that maximum flow cannot exceed capacity of minimum cut.

Notice in 3. we were improving flow be reducing the flow on $uw$. We "sent flow in the opposite direction".
For a digraph $G$, define $\overleftrightarrow{G}$ by adding for every edge $e$ also its **reverse** $\overleftarrow{e}$.
For $f$ and $u$ define **residual capacities** $u_f : E(\overleftrightarrow{G}) \to \mathbb{R}_+$

$$u_f(e) = u(e) - f(e) \qquad\qquad u_f(\overleftarrow{e}) = f(e)$$

Residual capacities ... how much extra we can send in each direction.
**Residual graph** $G_f$ is obtained from $\overleftrightarrow{G}$ by removing edges $e \in E(\overleftrightarrow{G})$ with $u_f(e) = 0$.
**Augmenting path** is an $s$-$t$ path in $G_f$.

**6:**

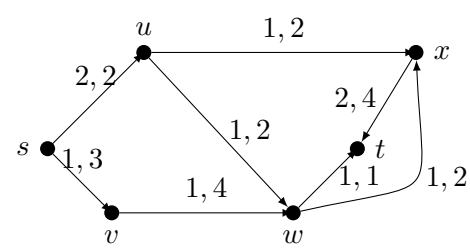

Construct the residual graph for

and find an augmenting path and increase the flow using the augmenting path.

**7:** How to update (to **augment** the flow $f$ using augmenting path in $\overleftrightarrow{G}$?